Eye Level Math

Reasoning

Draw lines to match the related pictures.

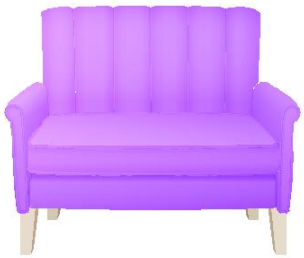

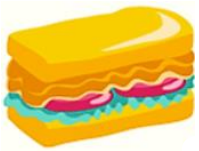

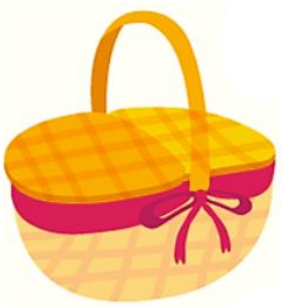

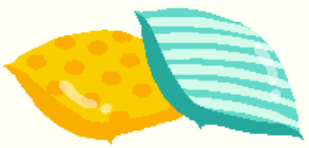

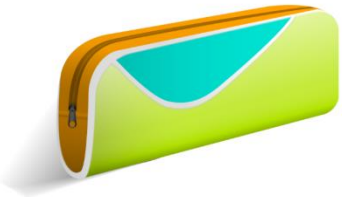

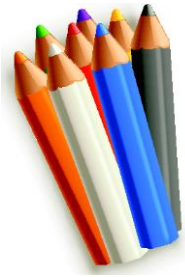

Circle the one that you can see in the sky.

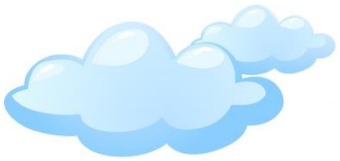

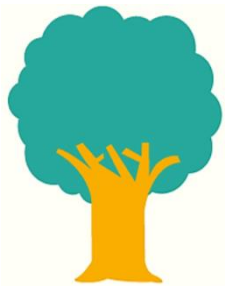

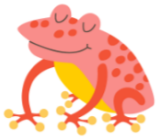

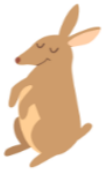

Geometry

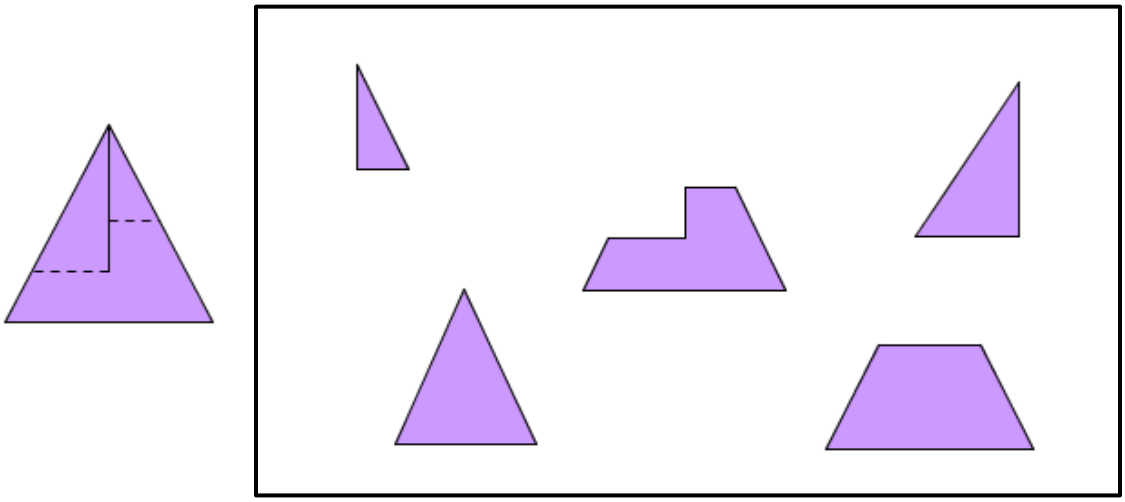

Circle the shapes that are made when the dotted lines are cut.

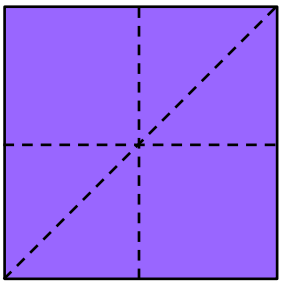

How many squares and triangles will be made when the dotted lines are cut?

Squares _____

Triangles _____

Patterns

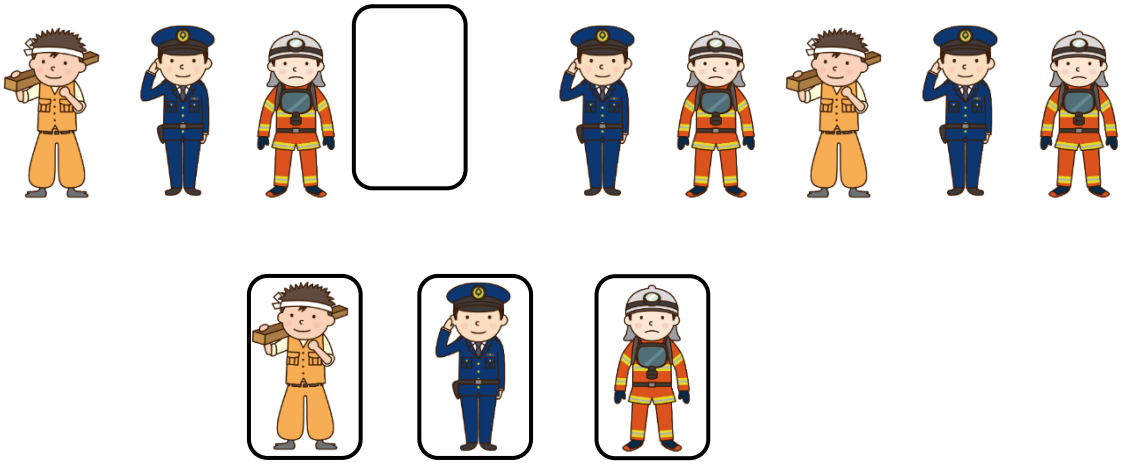

Circle the person that completes the pattern.

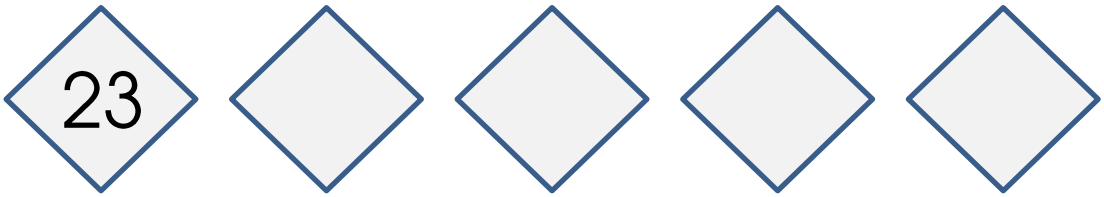

Look at the numbers in the shaded boxes. Find the pattern and write the correct numbers in the blank spaces.

23	24	25	26	27	28

Measurement

Circle the narrower one.

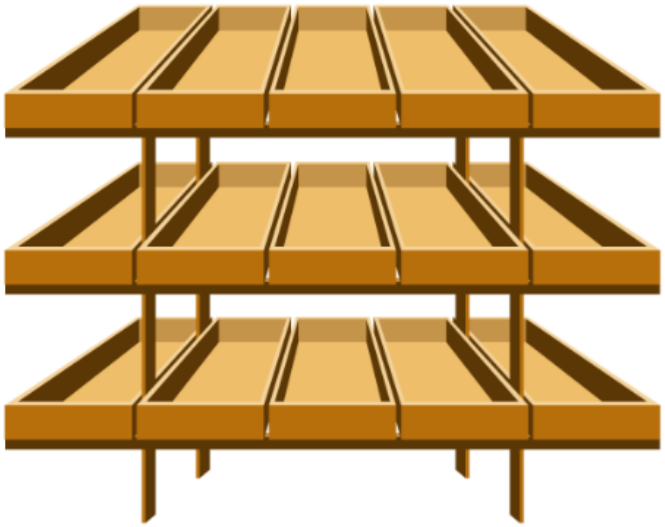

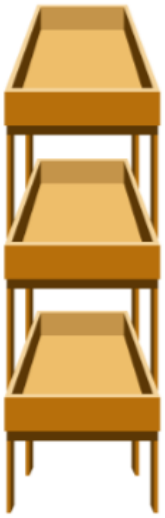

Look at the picture and circle the correct word in each sentence below.

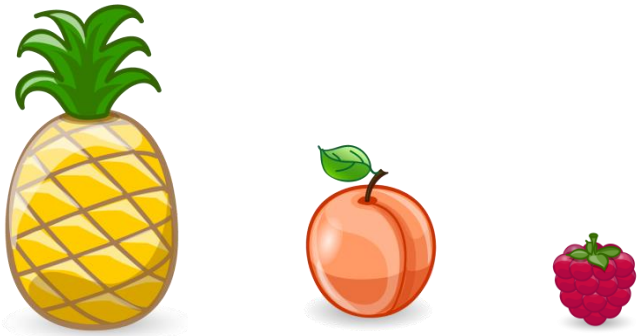

a) The peach is (bigger, smaller) than the raspberry.

b) The pineapple is (bigger, smaller) than the peach.

c) Among the raspberry, the peach, and the pineapple, the pineapple is the (biggest, smallest) fruit.