Eye Level Critical Thinking Math Challenge

數學邏輯思考大挑戰

SAMPLE PAPER

K2 Section

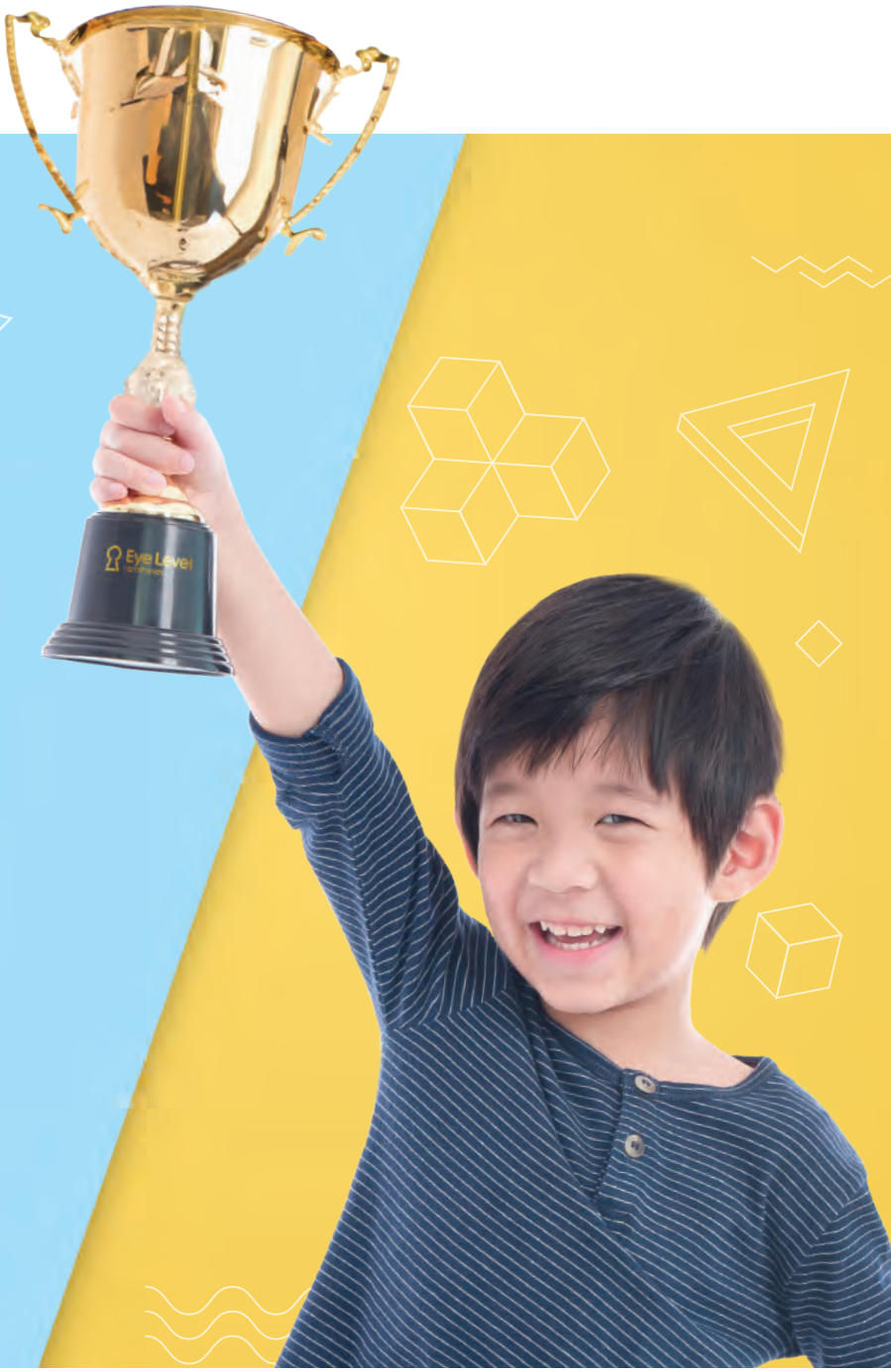

Candidate number 考生編號 _____

Name 姓名 _____

Seat number 座位編號 _____

Copyright 2023 by Daekyo Hong Kong Co. Ltd. All rights reserved

© 2023大教香港有限公司 版權所有 不得翻印

Instructions 簡介:

- ✓ 30 interesting questions in 30 minutes
- ✓ We will read the questions for you
  (In both Cantonese and English)
- ✓ Pencils, erasers, admission ticket
- ✓ Stay in your seat
- ✓ If you need help, raise your hand
- ✓ Enjoy ☺

- ✗ Foods or drinks
- ✗ Mobile phones, calculators
- ✗ Look at others' papers
- ✗ Disturb others

Copyright 2023 by Daekyo Hong Kong Co. Ltd. All rights reserved

1

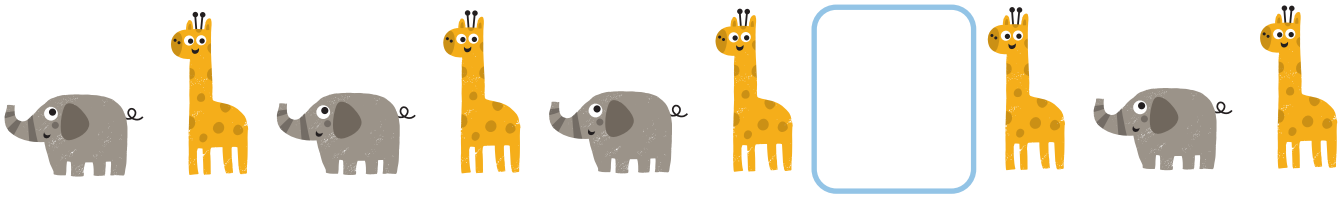

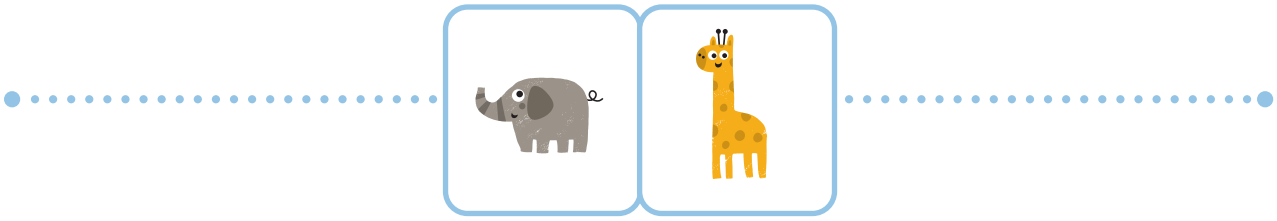

Circle the object that completes the pattern.
請圈出正確答案以完成排序。

2

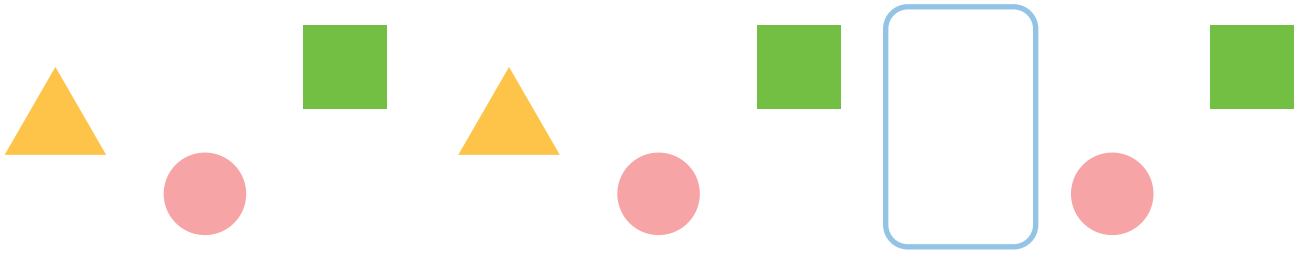

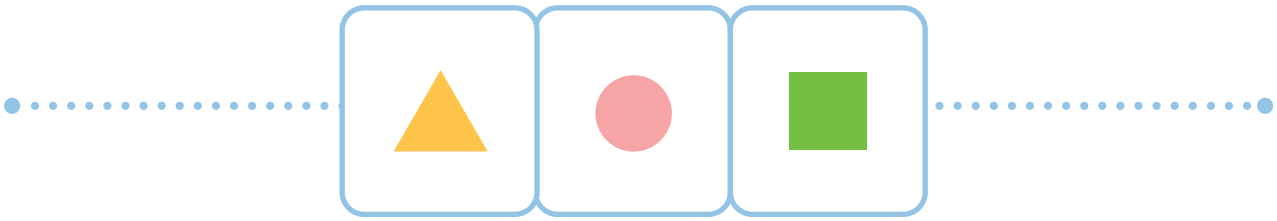

Circle the object that completes the pattern.
請圈出正確答案以完成排序。

Copyright 2023 by Daekyo Hong Kong Co. Ltd. All rights reserved

3

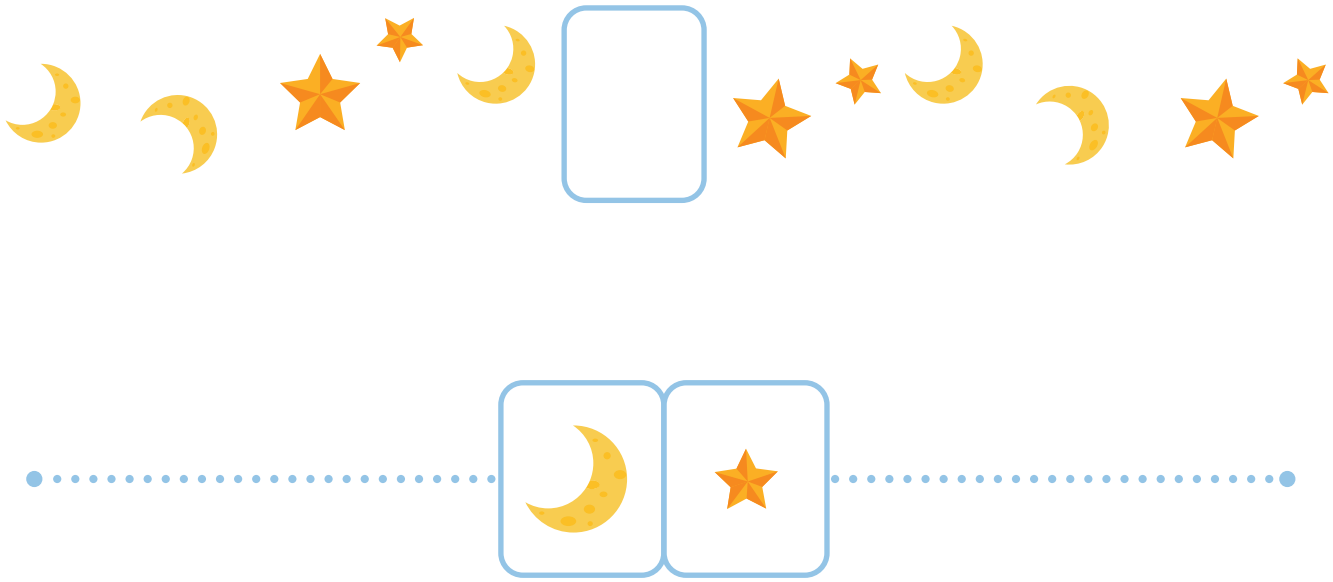

Circle the object that completes the pattern.
請圈出正確答案以完成排序。

4

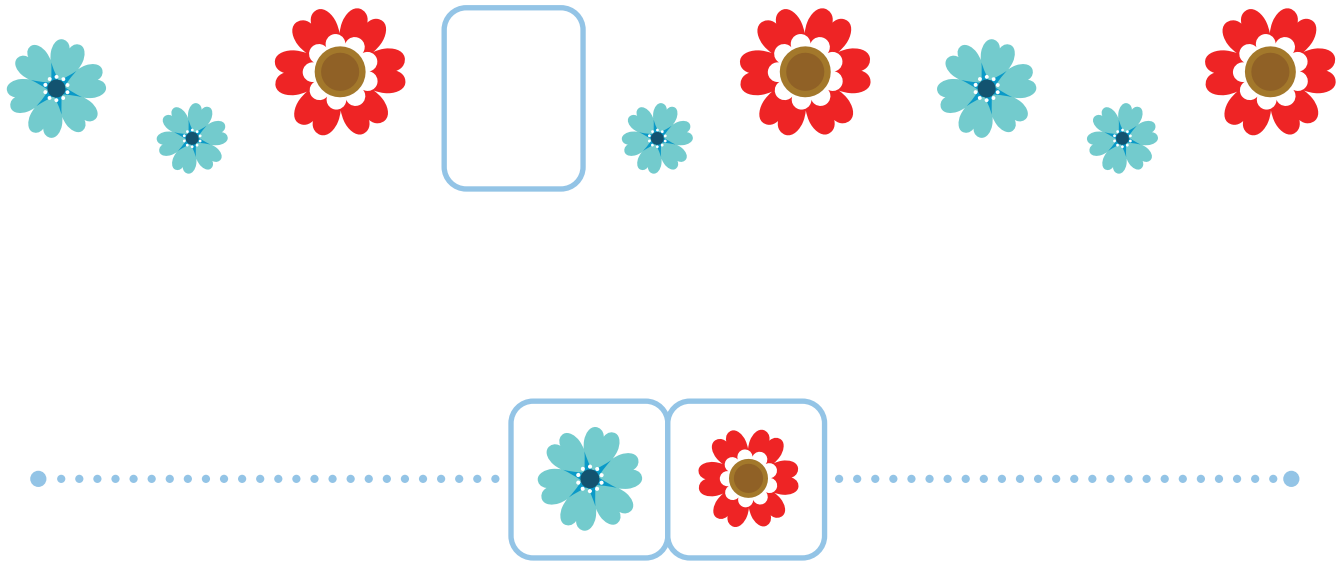

Circle the object that completes the pattern.
請圈出正確答案以完成排序。

Copyright 2023 by Daekyo Hong Kong Co. Ltd. All rights reserved

5

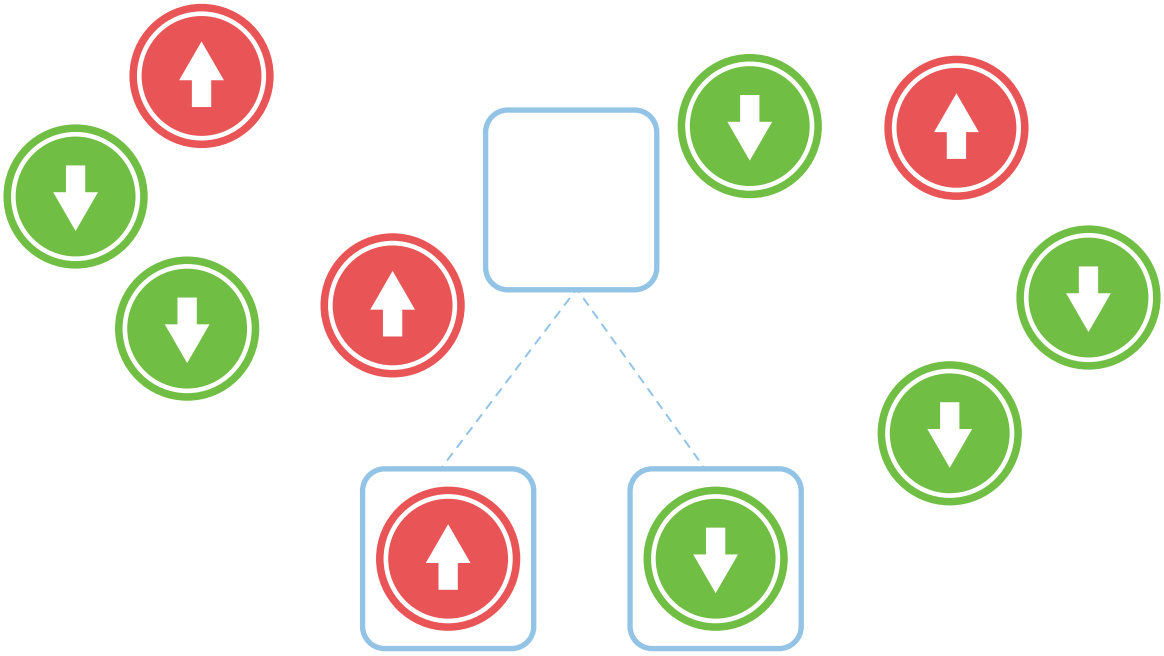

Draw a line to the object that completes the pattern.
請連線至正確答案以完成排序。

6

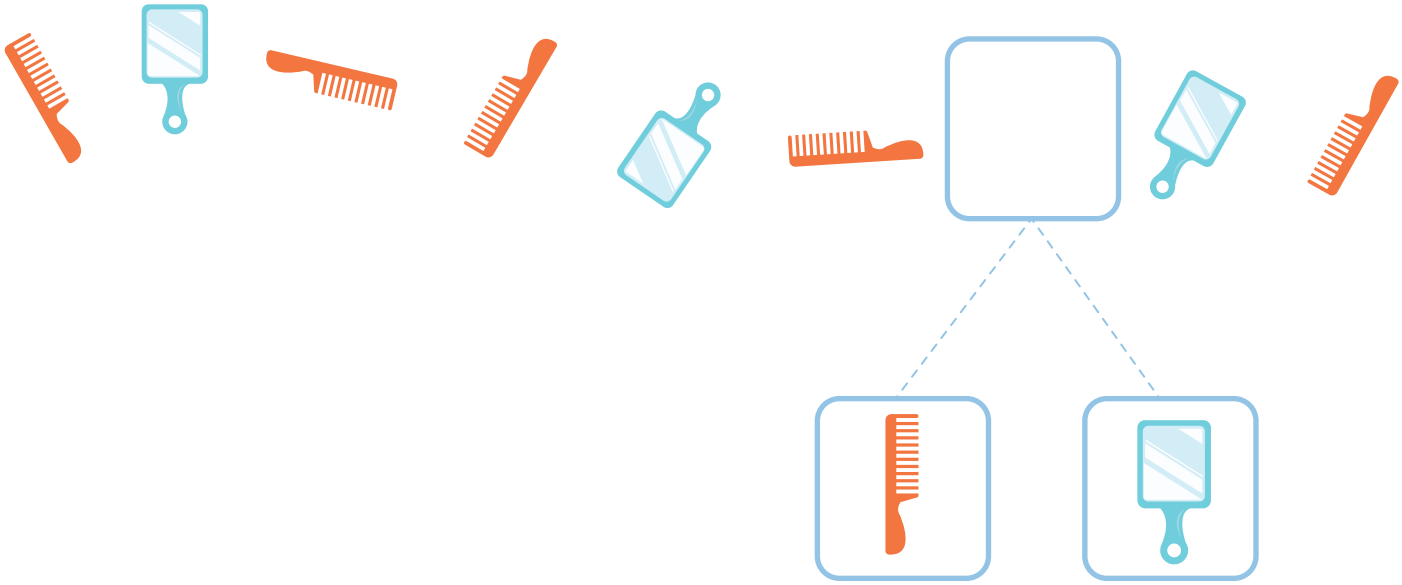

Draw a line to the object that completes the pattern.
請連線至正確答案以完成排序。

Copyright 2023 by Daekyo Hong Kong Co. Ltd. All rights reserved

7

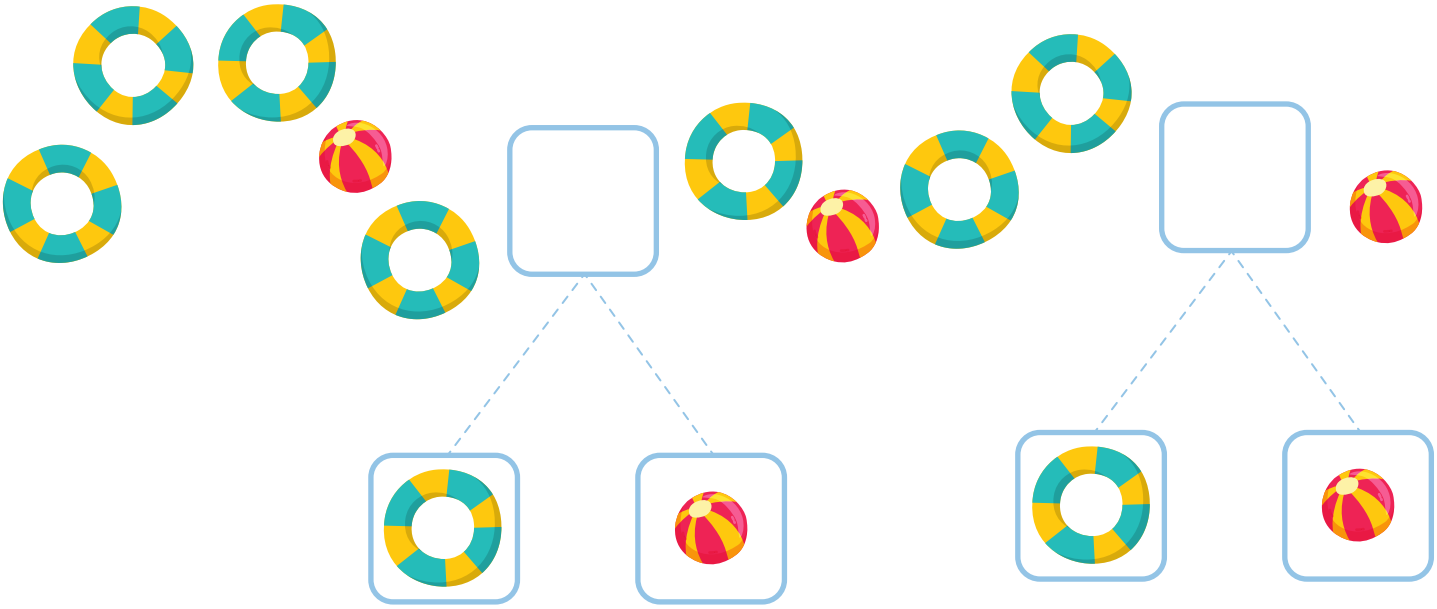

Draw a line to the object that completes the pattern.
請連線至正確答案以完成排序。

8

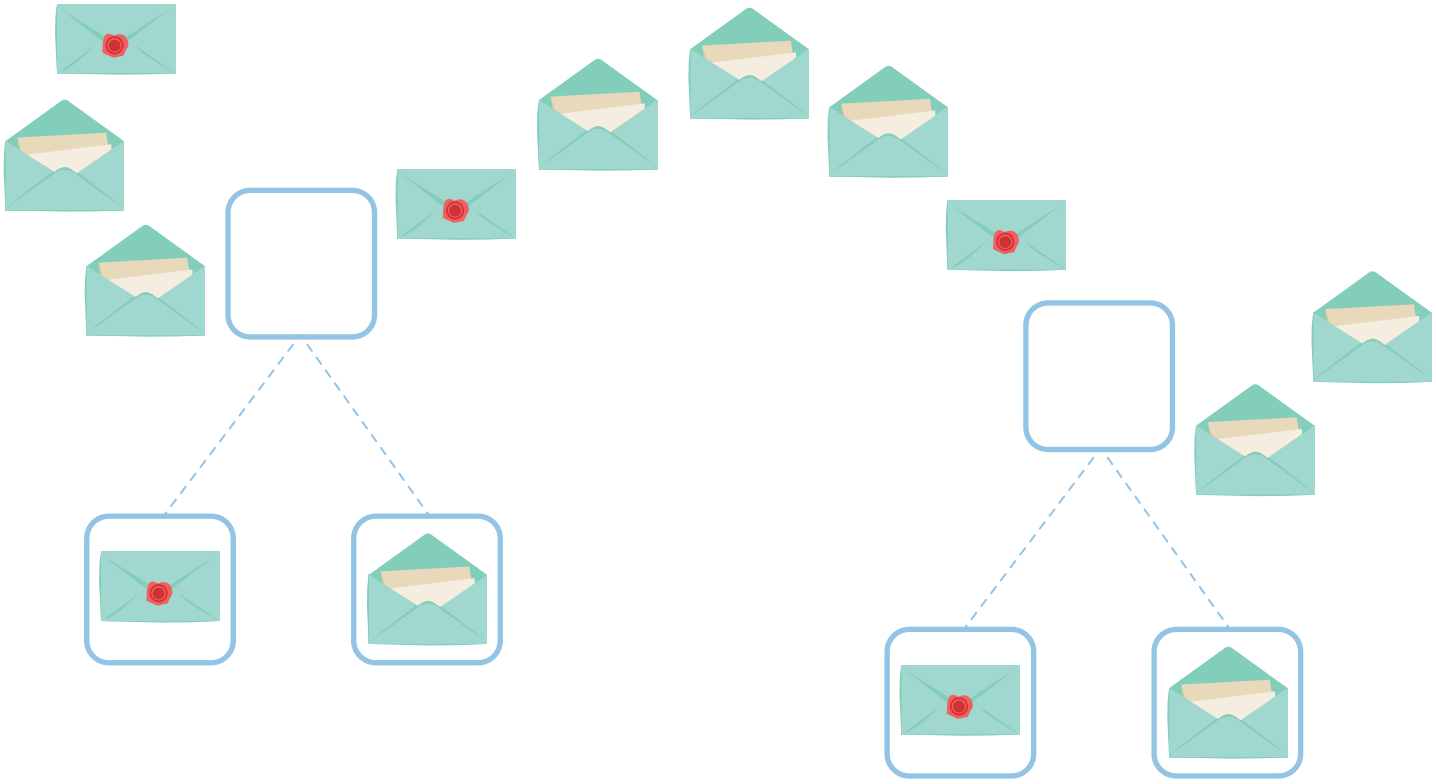

Draw a line to the object that completes the pattern.
請連線至正確答案以完成排序。

Copyright 2023 by Daekyo Hong Kong Co. Ltd. All rights reserved

9

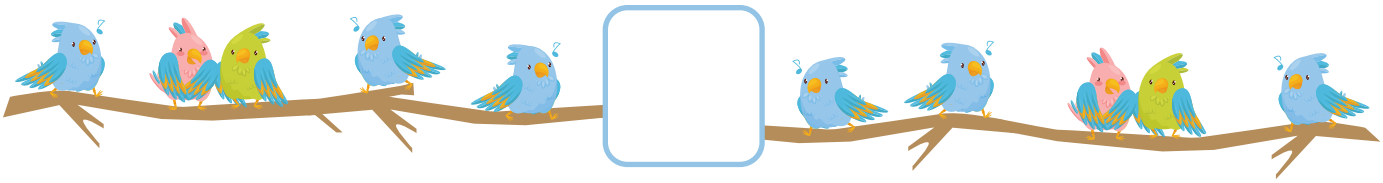

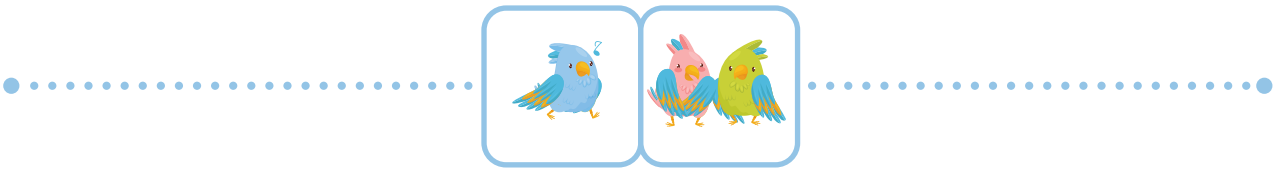

Circle the object that completes the pattern.
請圈出正確答案以完成排序。

10

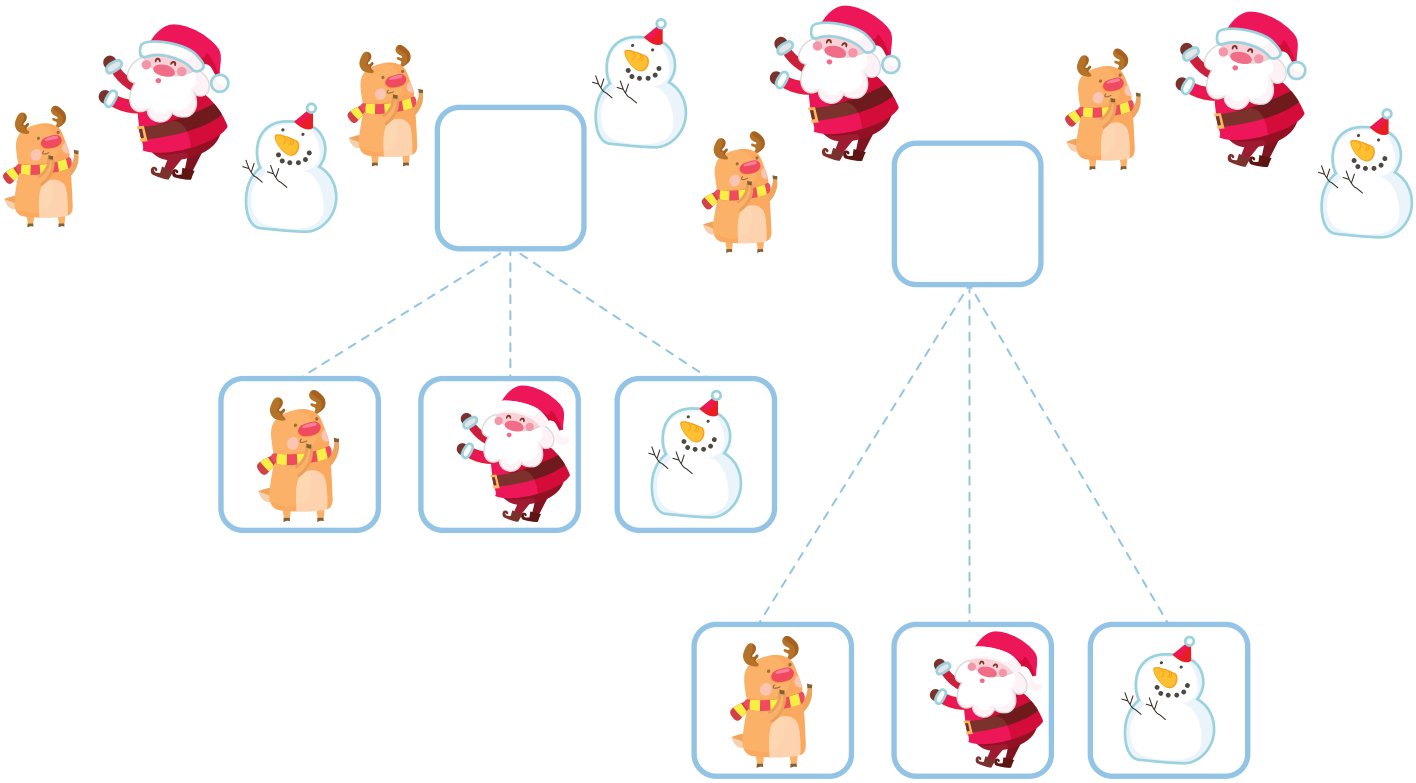

Draw a line to the object that completes the pattern.
請連線至正確答案以完成排序。

Copyright 2023 by Daekyo Hong Kong Co. Ltd. All rights reserved

11 Count the number of shapes and circle the correct answers below.
請數出下列各圖形的數量，並圈出正確答案。

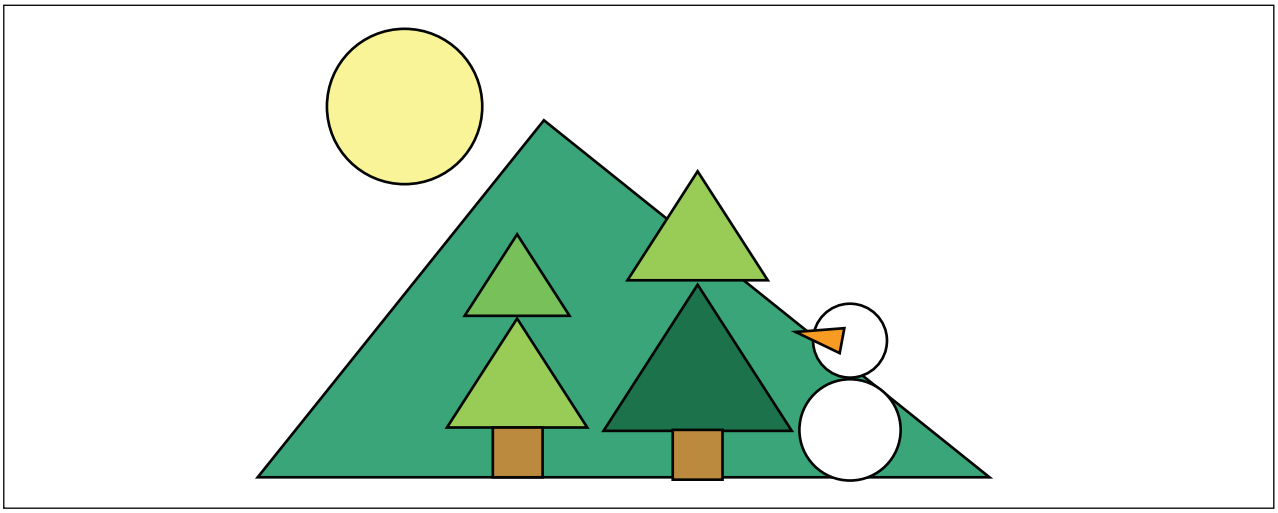

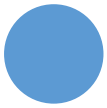

Circle 圓形: 1 2 3 4 5 6

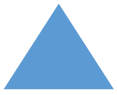

Triangle 三角形: 1 2 3 4 5 6

12

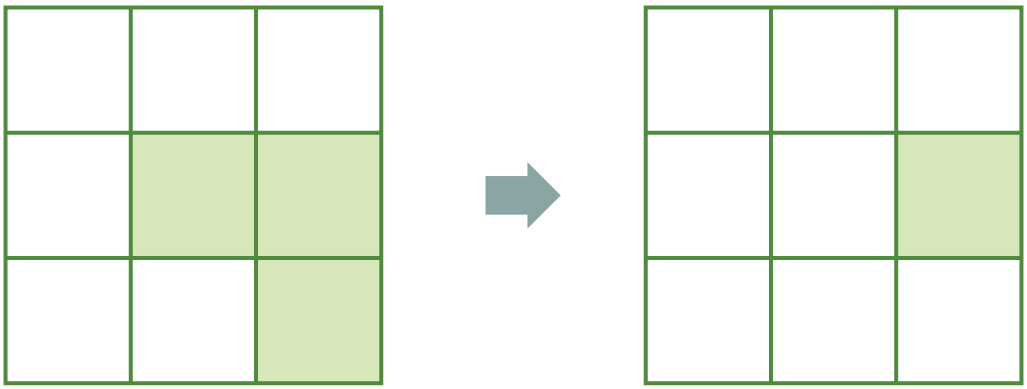

Complete the figure on the right to match the figure on the left.
請完成右圖，使右圖與左圖相同。

Copyright 2023 by Daekyo Hong Kong Co. Ltd. All rights reserved

13

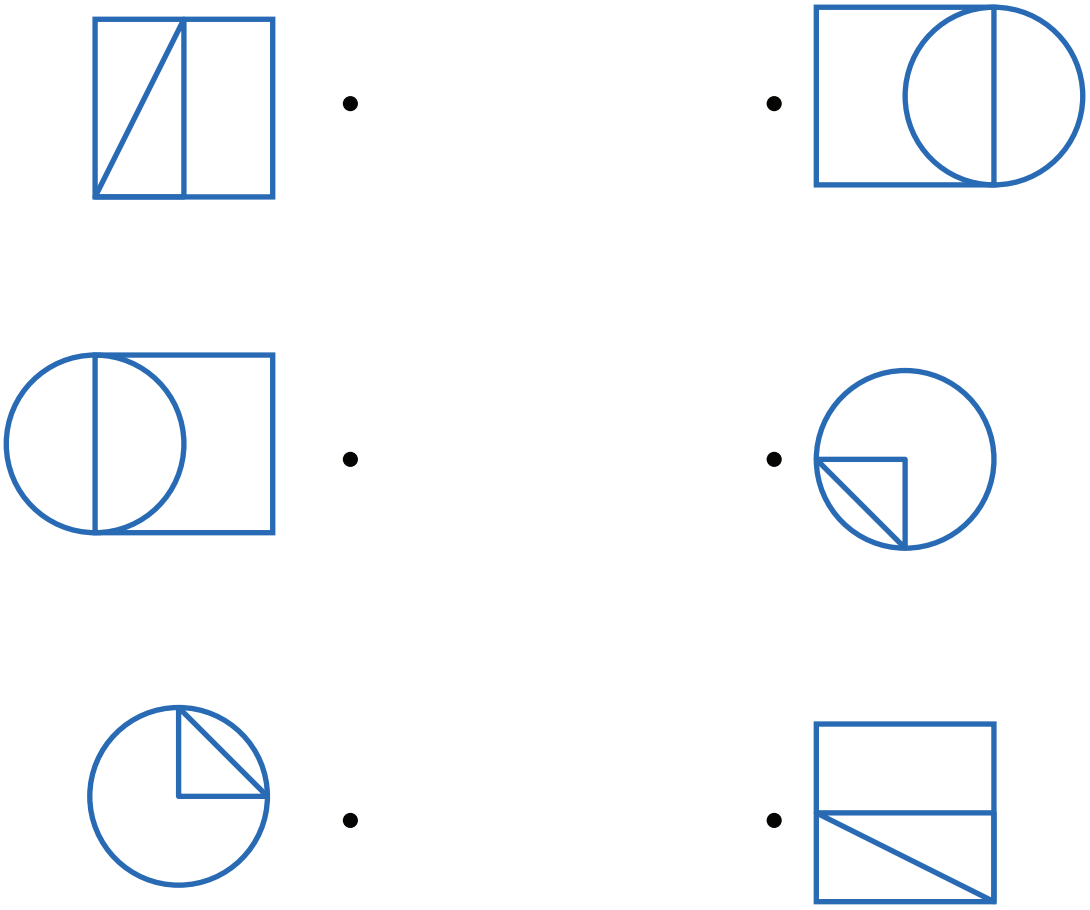

Draw lines to match the figures that are the same.
請連線將相同的圖形連起來。

14

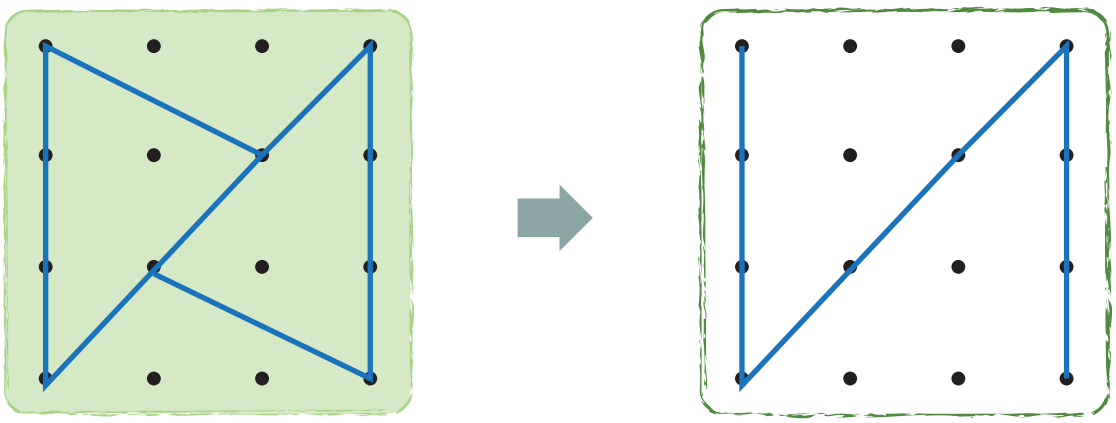

Complete the figure on the right to match the figure on the left.
請完成右圖，使右圖與左圖相同。

Copyright 2023 by Daekyo Hong Kong Co. Ltd. All rights reserved

15

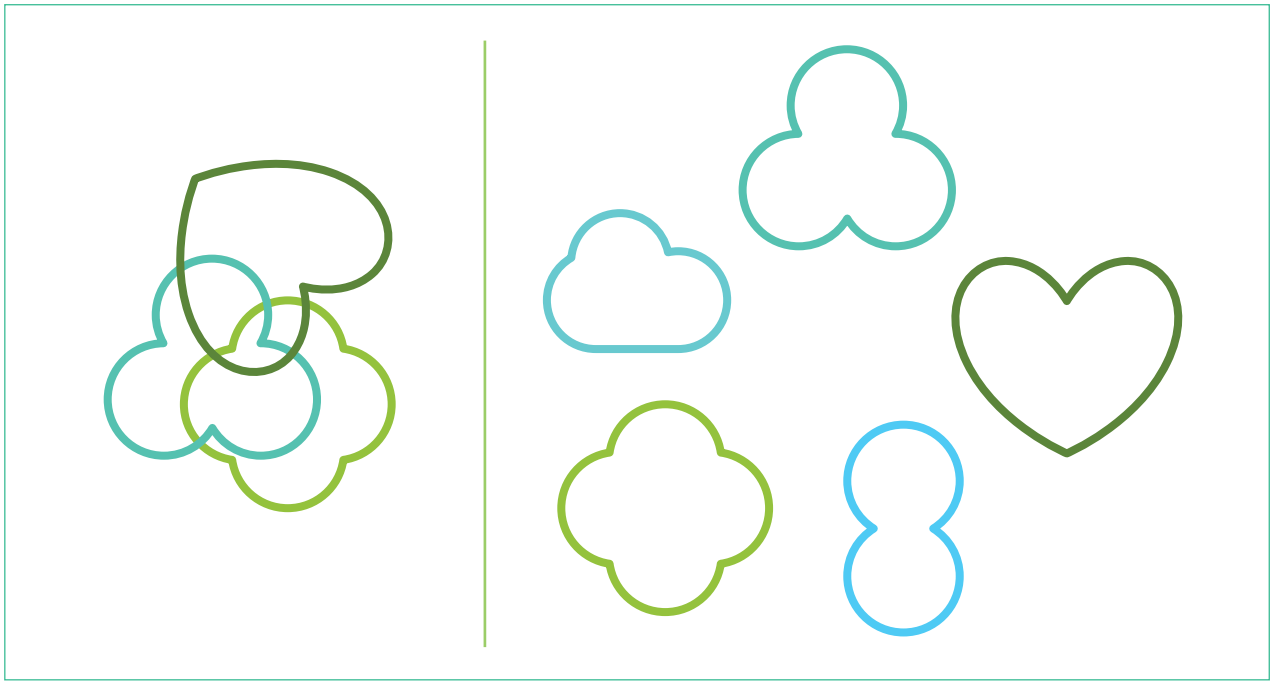

Find and circle all the images on the right that are on the left.
請在右邊圈出所有在左邊出現的圖形。

16 Draws lines to the shapes that make a Triangle 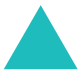 .
請連線將可以組成三角形 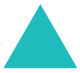 的圖案連起來。

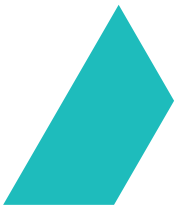

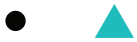

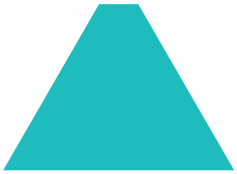

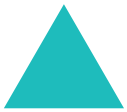

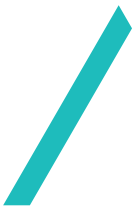

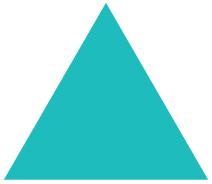

Copyright 2023 by Daekyo Hong Kong Co. Ltd. All rights reserved

17

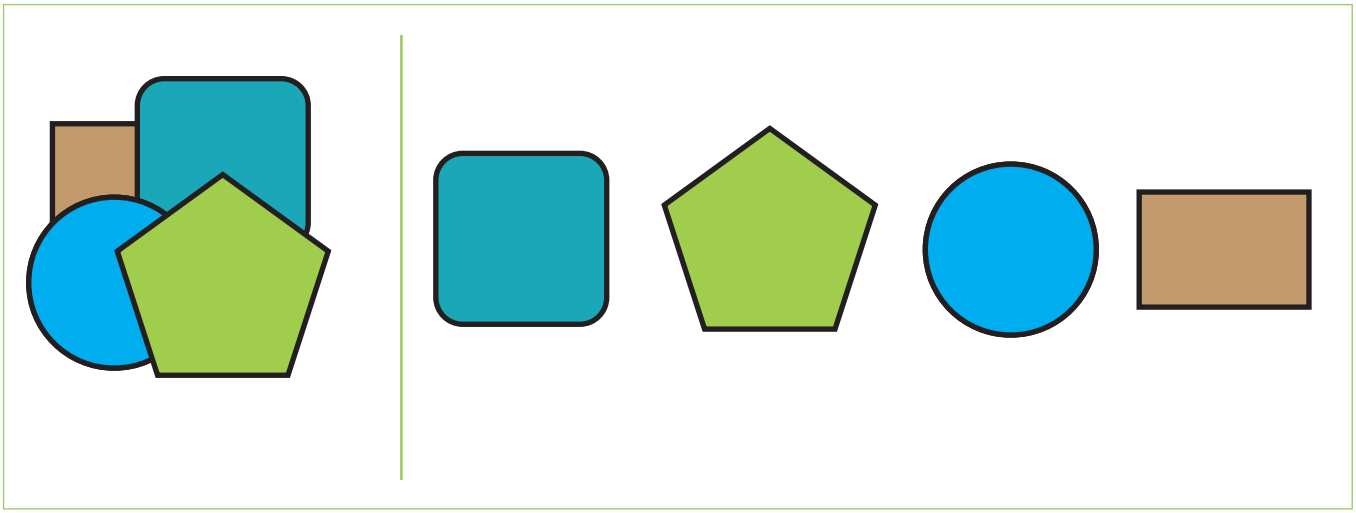

Look at the overlapped figures and circle the one that is at the bottom.
觀察以下重疊的圖形，並圈出最底的一個。

18

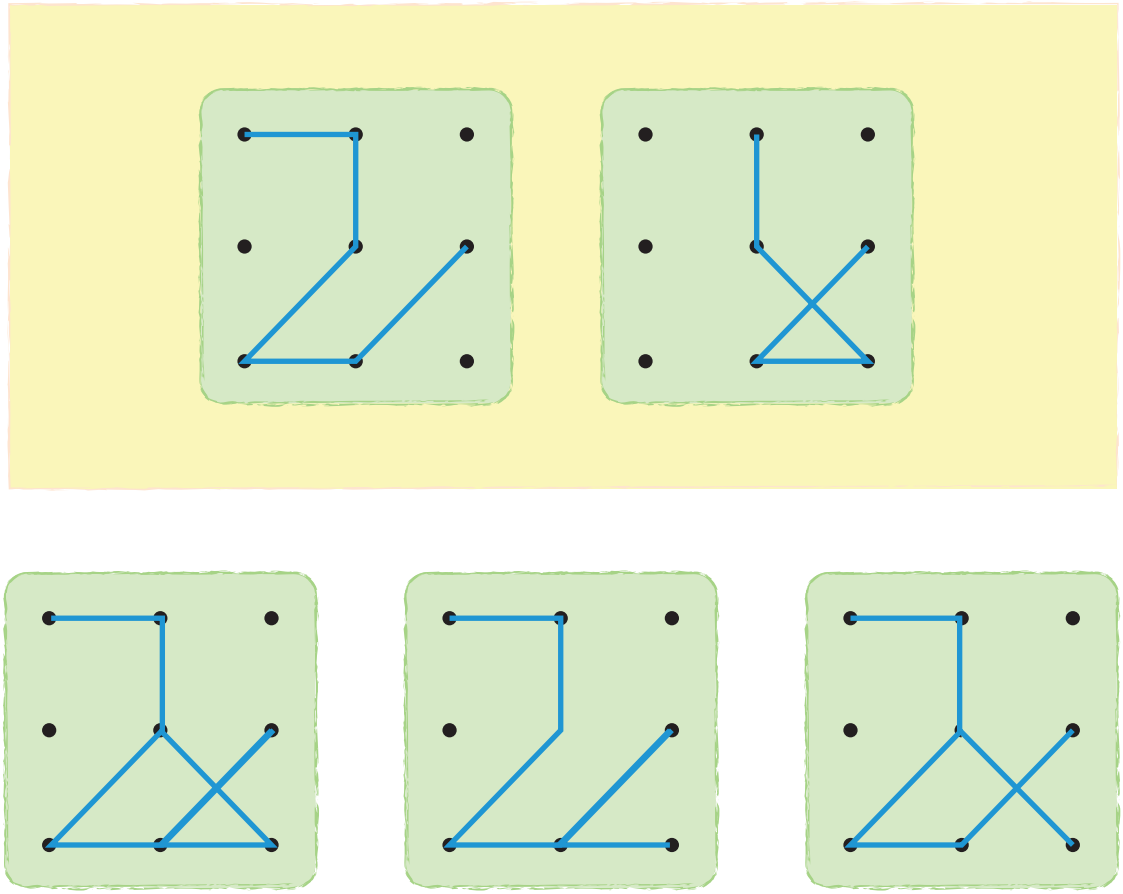

Combine the top two figures. Then circle the new figure below.
將上面的兩個圖案合併，並在下面圈出合併後的新圖案。

Copyright 2023 by Daekyo Hong Kong Co. Ltd. All rights reserved

19

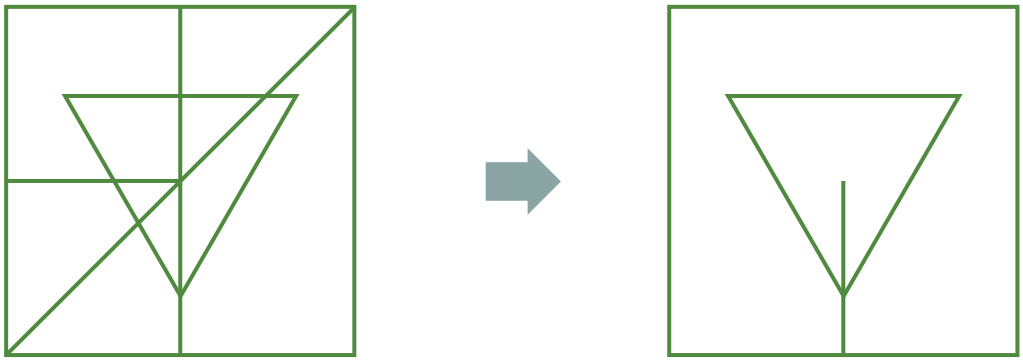

Draw the missing lines on the right to match the figure on the left.
請在右圖畫上缺少了的線，使右圖與左圖相同。

20

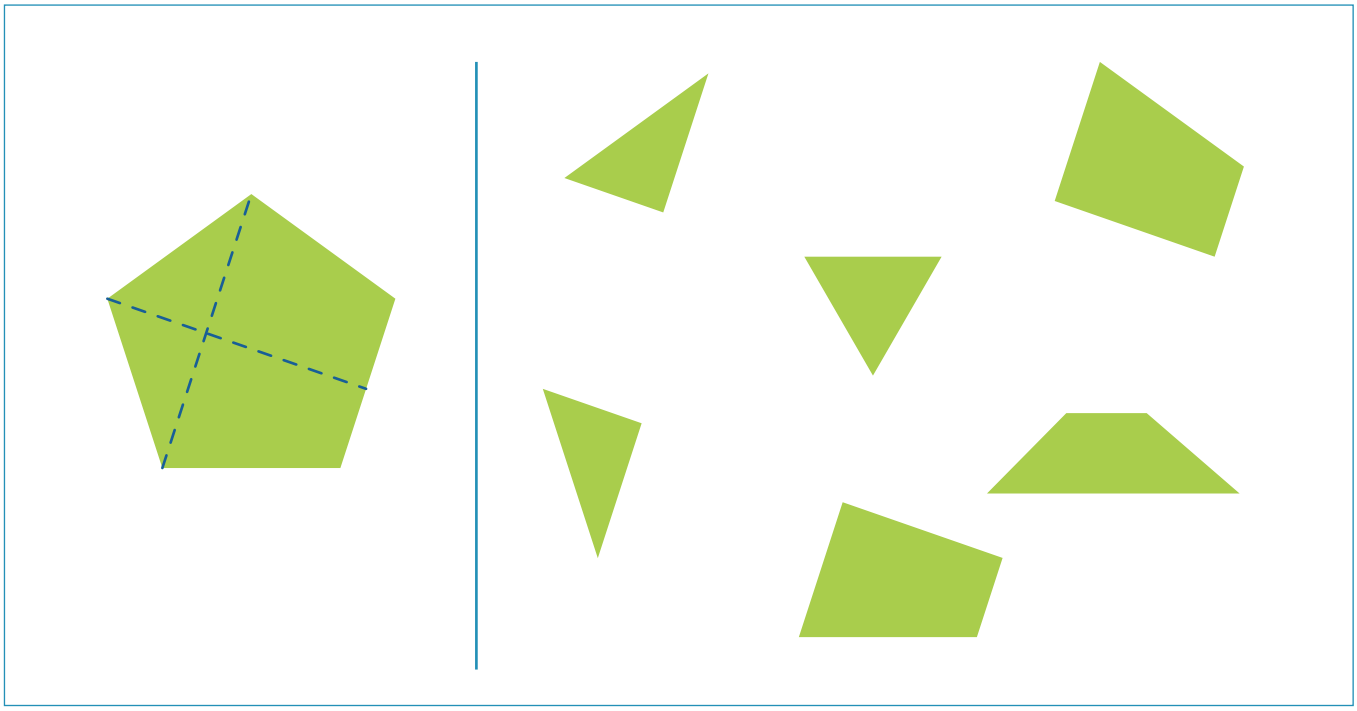

Circle all the shapes that are made when the dotted lines are cut.
請圈出沿虛線剪開後可得到的所有圖案。

Copyright 2023 by Daekyo Hong Kong Co. Ltd. All rights reserved

21 Look at the overlapped figures and number them in order starting from the bottom. Circle the answers.
觀察以下重疊的圖形，然後把它們由底至面順序排列。請圈出答案。

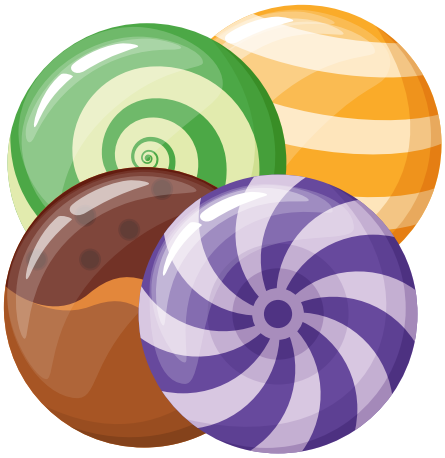

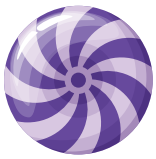

1 2 3 4

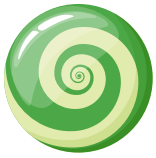

1 2 3 4

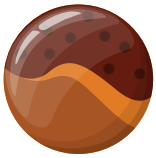

1 2 3 4

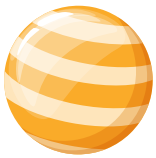

1 2 3 4

Copyright 2023 by Daekyo Hong Kong Co. Ltd. All rights reserved

22

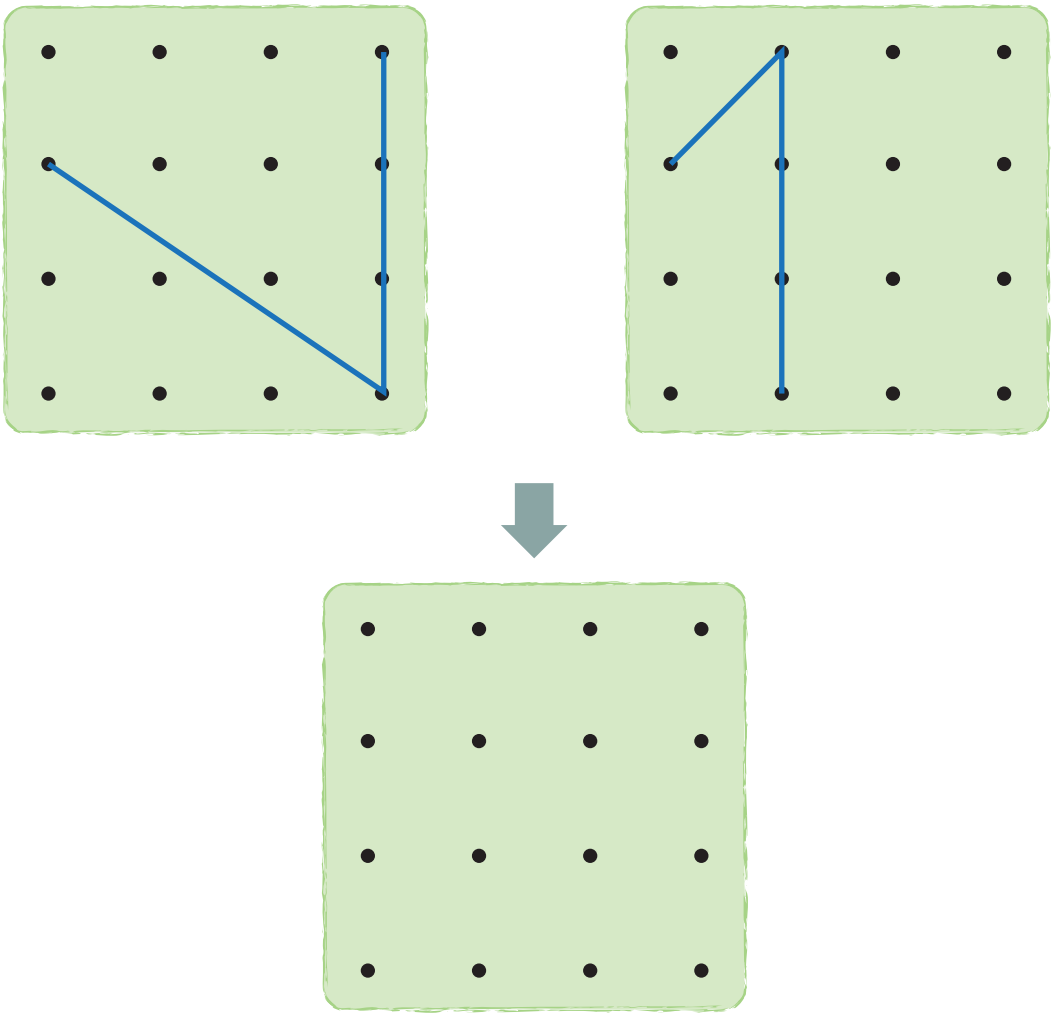

Combine the top two figures to make a new figure below.
將上面的兩個圖案合併，並在下面的位置畫出合併後的新圖案。

23

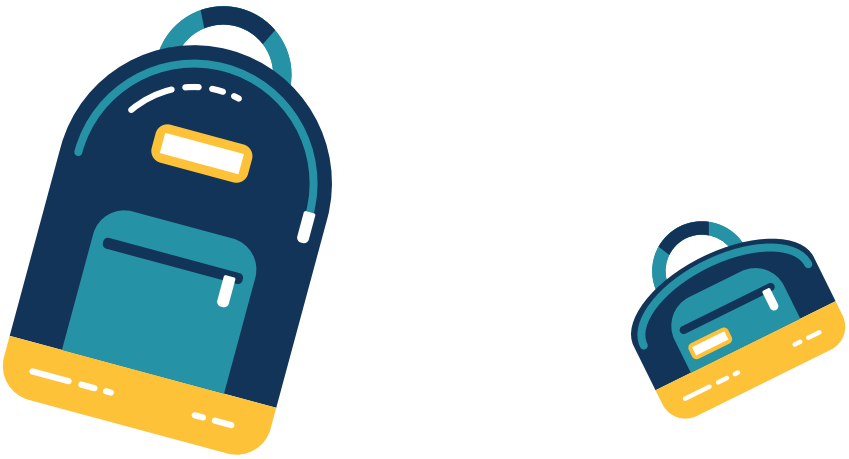

Look at the picture and circle the bigger one.
觀察圖片並圈出較大的一個。

Copyright 2023 by Daekyo Hong Kong Co. Ltd. All rights reserved

24

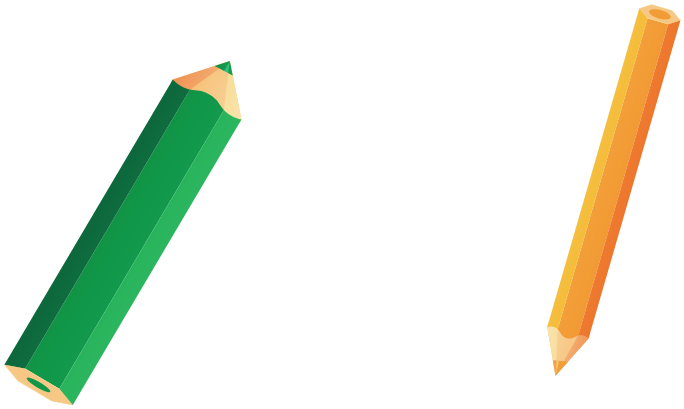

Look at the picture and circle the thinner one.
觀察圖片並圈出較薄的一個。

25

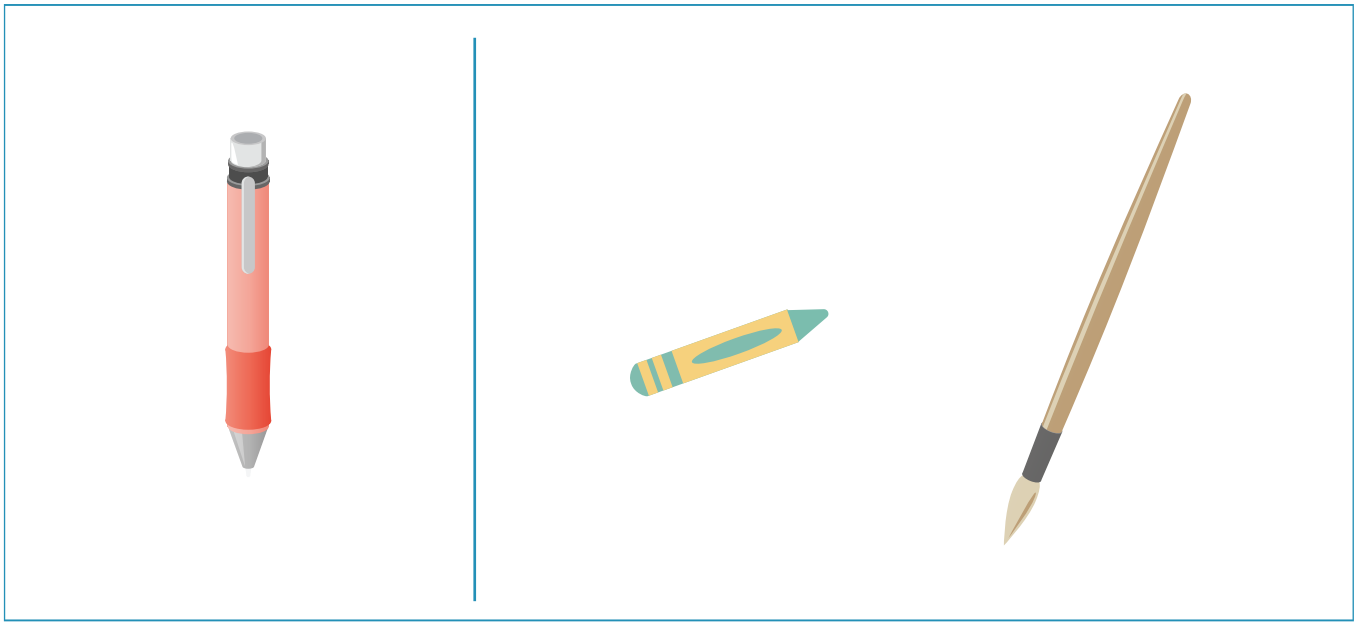

Circle the object on the right that is shorter than the one on the left.
圈出右邊的一個是比左邊短的。

Copyright 2023 by Daekyo Hong Kong Co. Ltd. All rights reserved

26

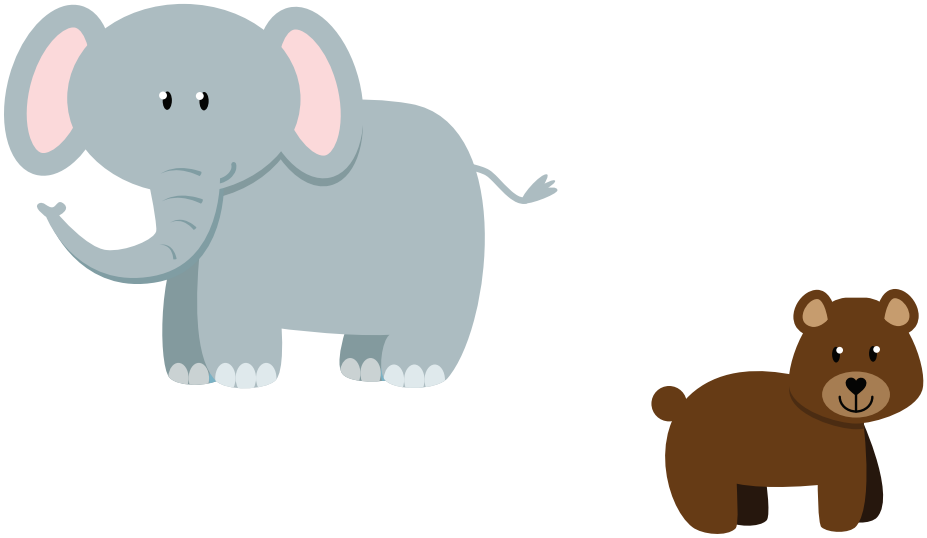

Look at the picture and circle the correct word in each sentence below.
觀眾圖片並從句子中圈出正確的答案。

The elephant is (smaller / bigger) than the bear.

大象比熊 (大 / 小) 。

Copyright 2023 by Daekyo Hong Kong Co. Ltd. All rights reserved

27

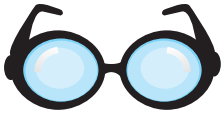

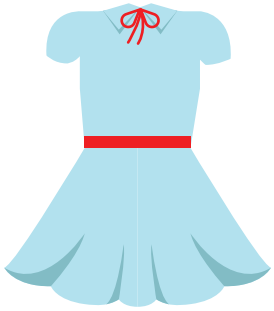

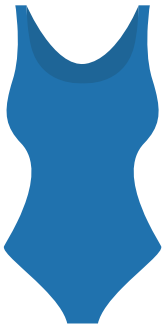

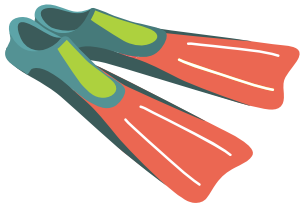

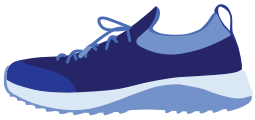

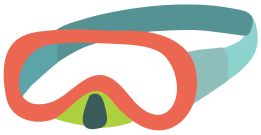

Draw lines to match the related pictures.
請將有關聯的圖片連線。

Copyright 2023 by Daekyo Hong Kong Co. Ltd. All rights reserved

28

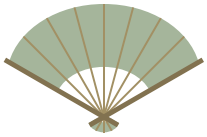

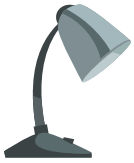

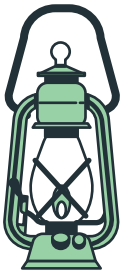

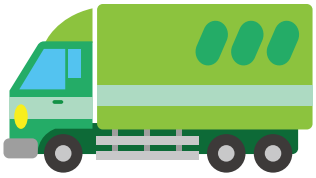

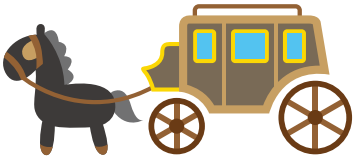

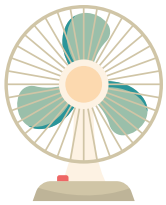

Draw lines to match the related pictures.
請將有關聯的圖片連線。

29

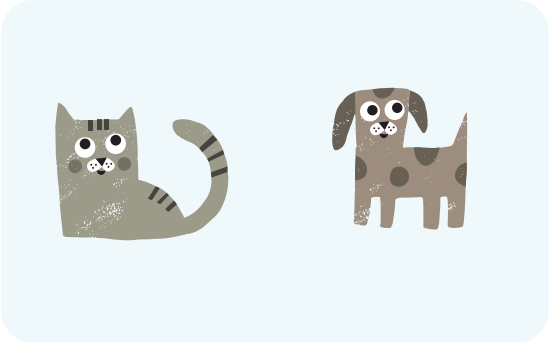

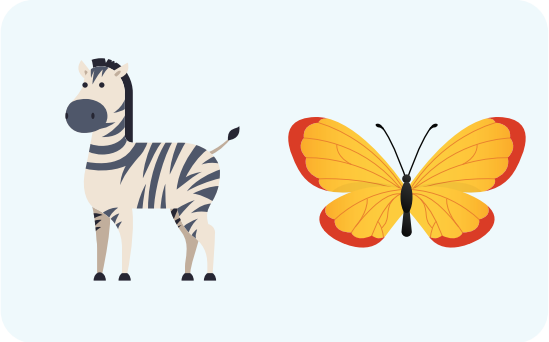

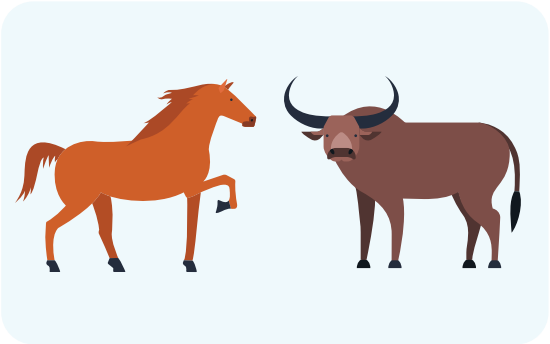

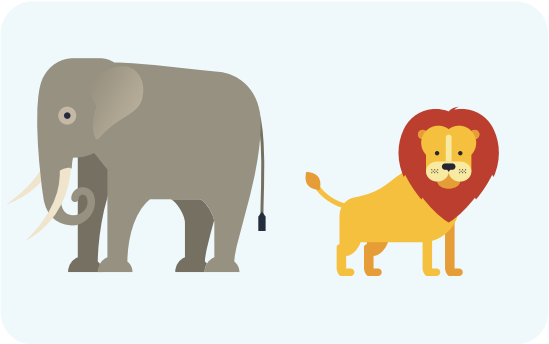

Circle the pair that is not related.
請圈出沒有關聯的一組。

Copyright 2023 by Daekyo Hong Kong Co. Ltd. All rights reserved

30

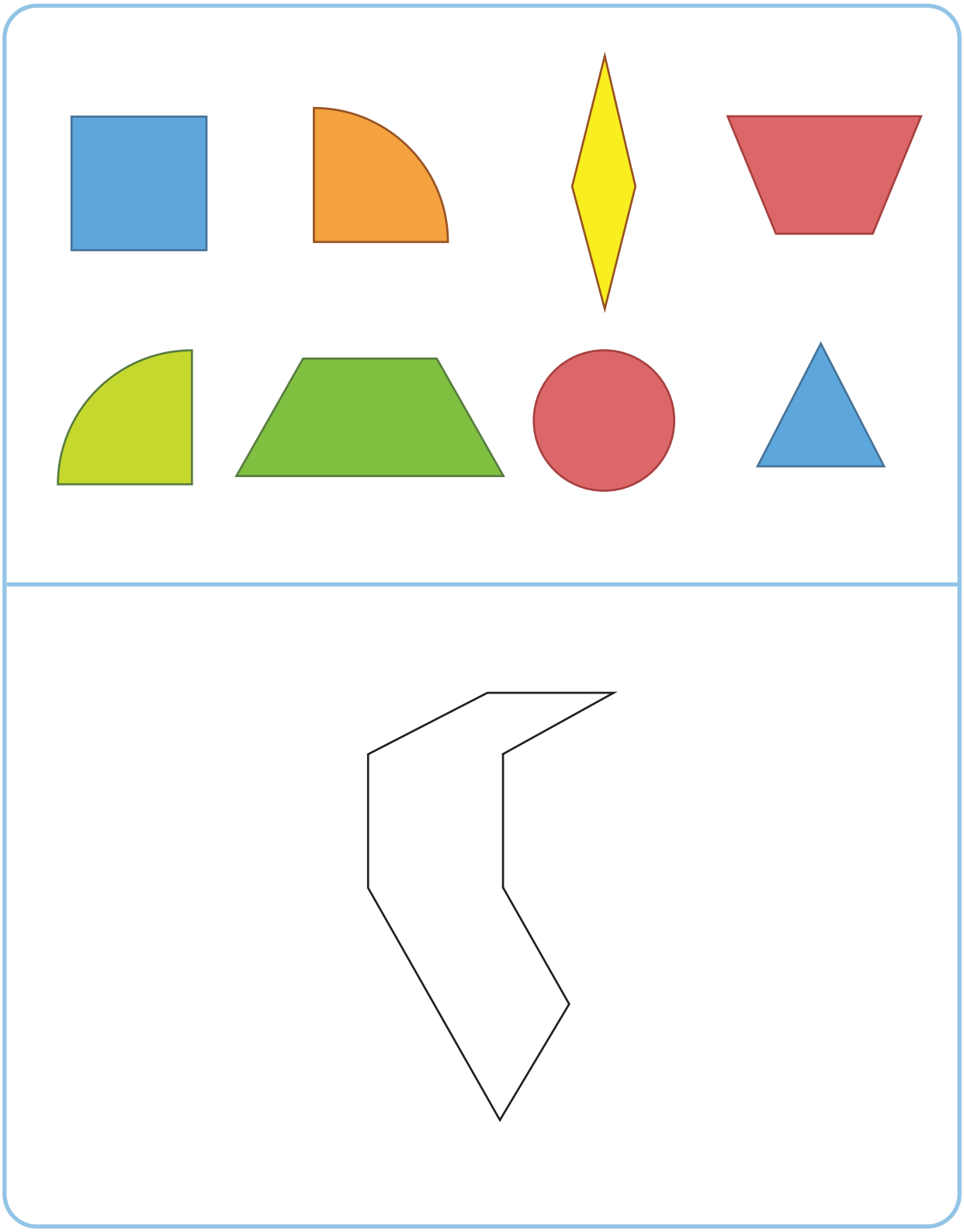

Circle all correct shapes above to make the figure below.
請圈出上面所有正確的形狀以組成下面的圖案。

- The End -

- Check your answers carefully
- Remain seated and keep quiet

-全卷完 -

- 請仔細檢查答案
- 請保持安靜

Copyright 2023 by Daekyo Hong Kong Co. Ltd. All rights reserved

I am the key.